Name: _____

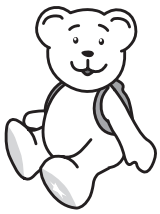

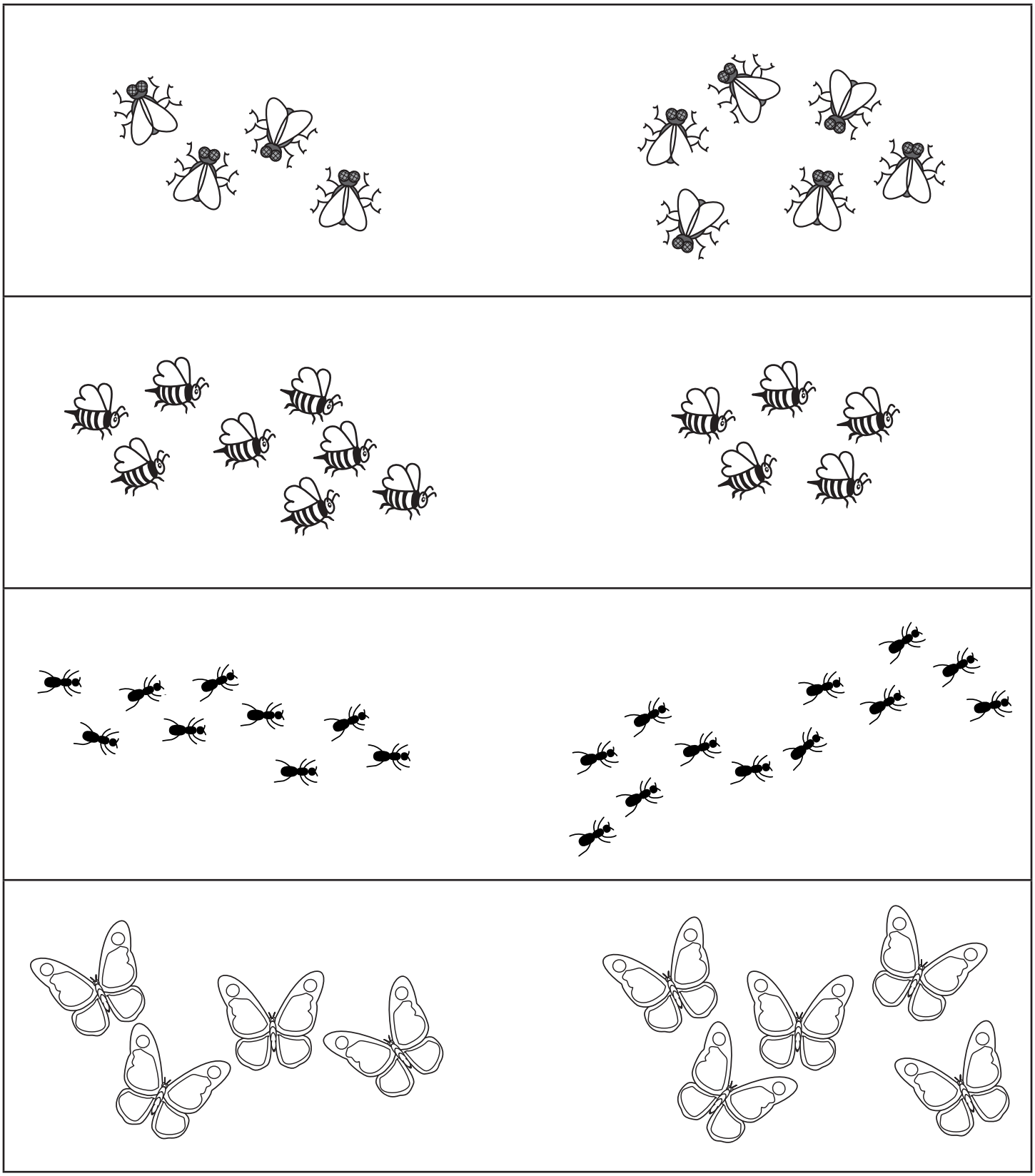

Less than - which group of insects has less?

Count the number of insects in each group. Then circle the group that has less.

Starfall®
teach.starfall.com