Name: _____

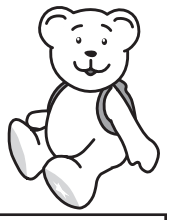

Match the Amount

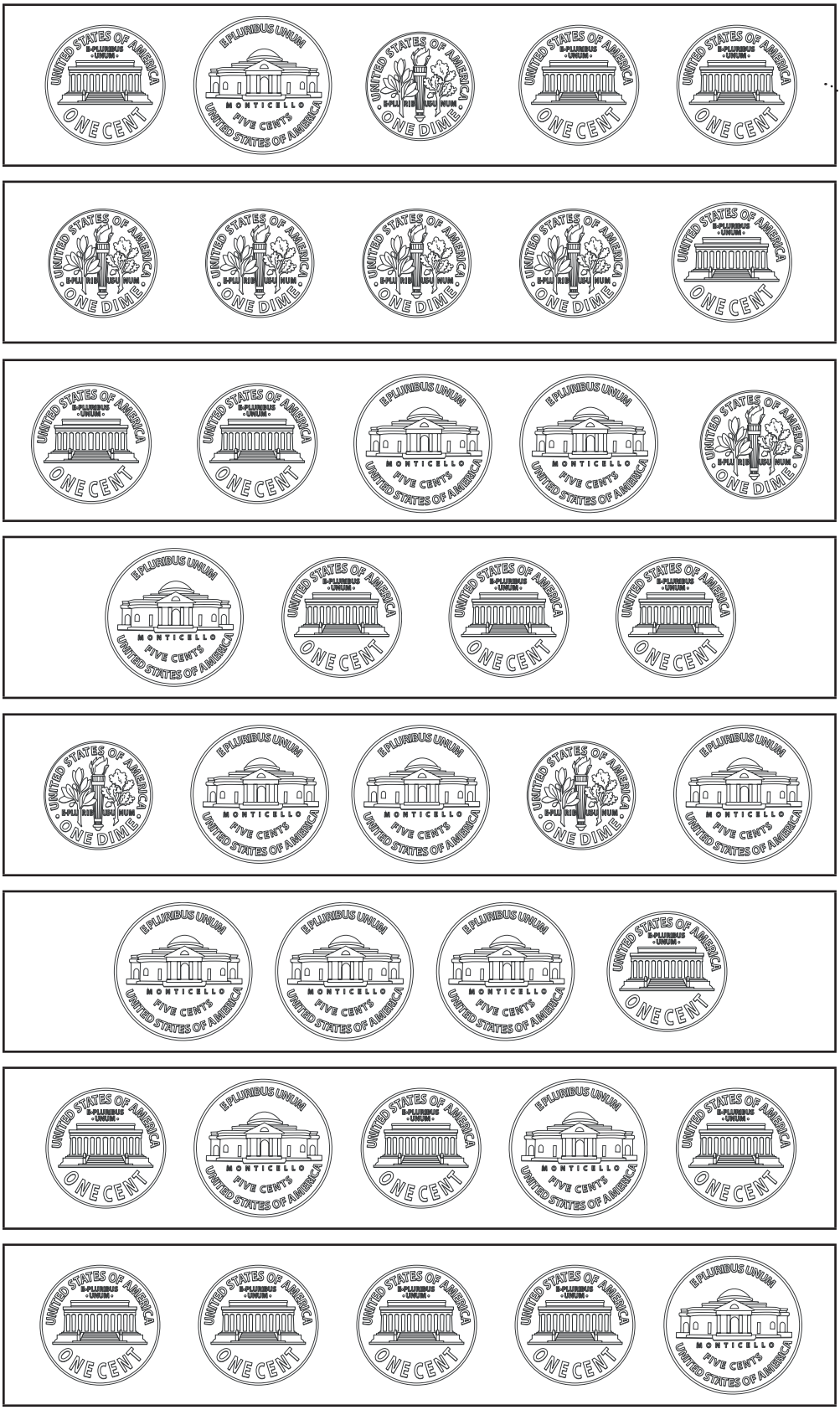

41¢

8¢

13¢

18¢

16¢

9¢

35¢

22¢

Draw a line from each set of coins to the correct total.

Starfall®
teach.starfall.com