Coin Monkey - 3

Name: _____

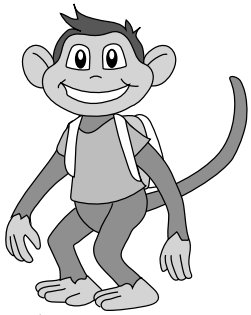

Add up the money in each group and write the answer in the box.

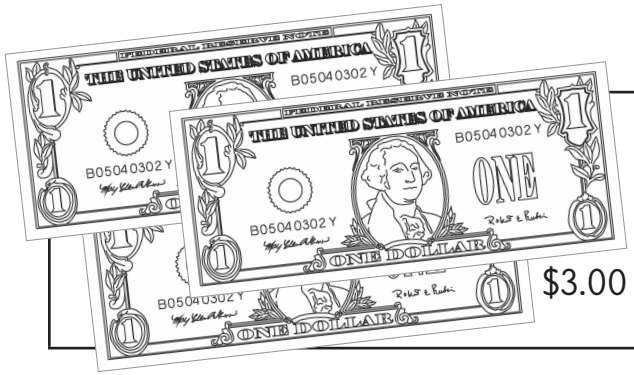

$3.00

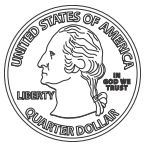

25¢

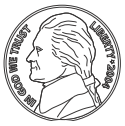

5¢

$ 3.30

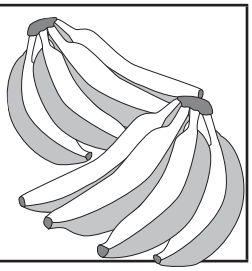

$1.00 One Dollar

25¢ 25¢ 25¢ $.

5¢ 5¢ 5¢ 5¢ 5¢

25¢ 25¢ 25¢ $.

$1.00 One Dollar

$1.00 One Dollar

5¢ 5¢ 5¢

$.

$1.00 One Dollar

$1.00 One Dollar

$1.00 One Dollar

25¢ 5¢ 5¢

$.

25¢ 25¢ 25¢

25¢ 25¢

$.

25¢ 25¢ 25¢ 25¢

$1.00 One Dollar

$.

$1.00 One Dollar

5¢ 5¢

25¢ 25¢

$.

$1.00 One Dollar

$1.00 One Dollar

$1.00 One Dollar

$1.00 One Dollar

5¢

$.