Name: _____

Multiply: 4 x ___

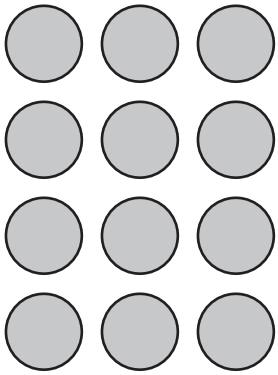

4 x ☐ = ☐

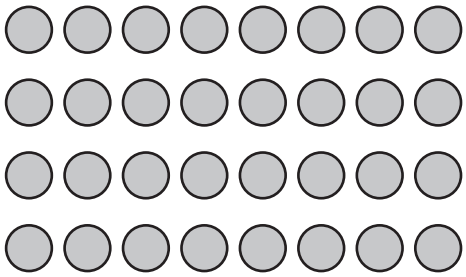

4 x ☐ = ☐

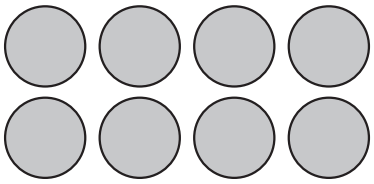

☐ x 4 = ☐

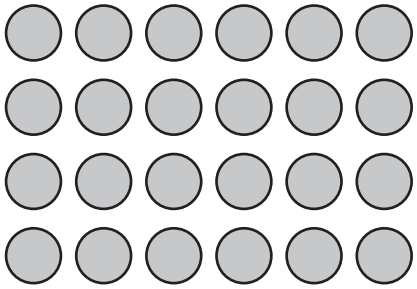

4 x ☐ = ☐

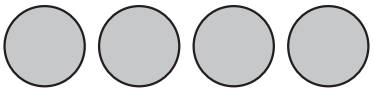

☐ x 4 = ☐

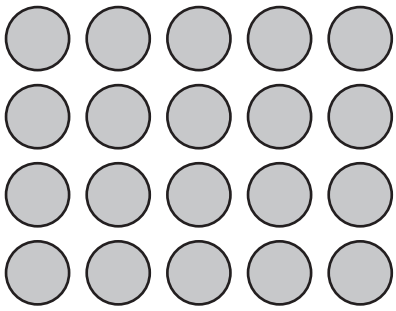

4 x ☐ = ☐

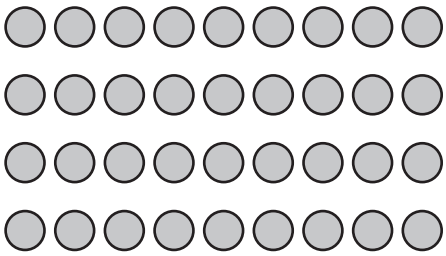

4 x ☐ = ☐

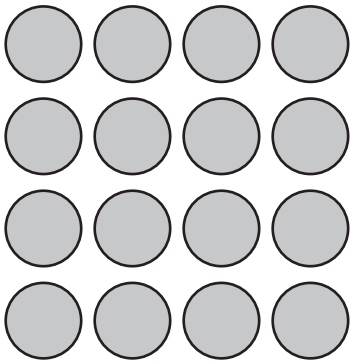

4 x ☐ = ☐

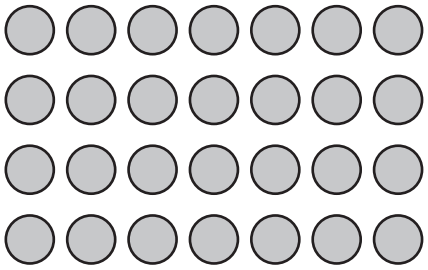

4 x ☐ = ☐