Name: _____

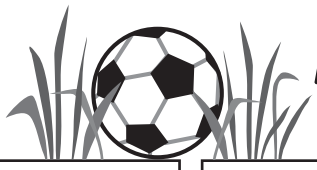

Multiply: 6 x ___

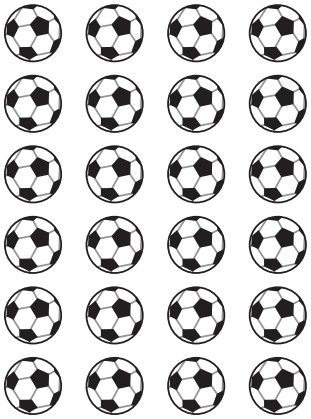

6 x ☐ = ☐

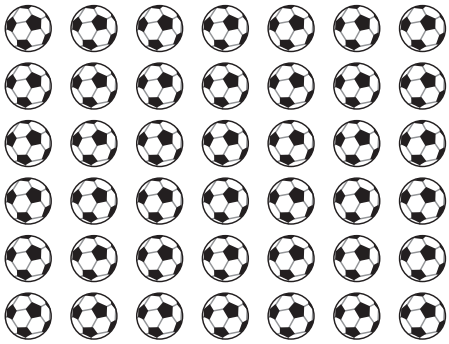

6 x ☐ = ☐

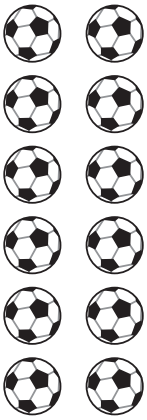

6 x ☐ = ☐

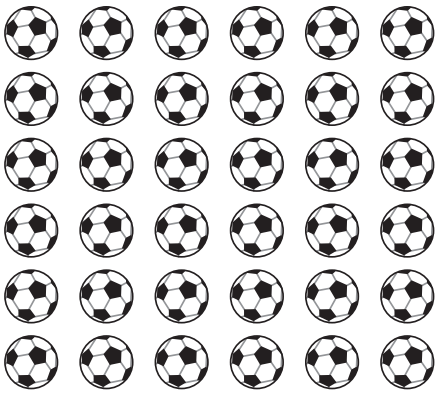

6 x ☐ = ☐

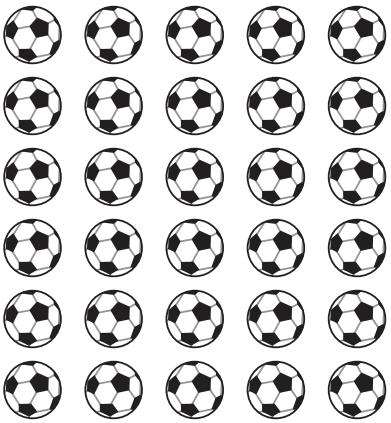

6 x ☐ = ☐

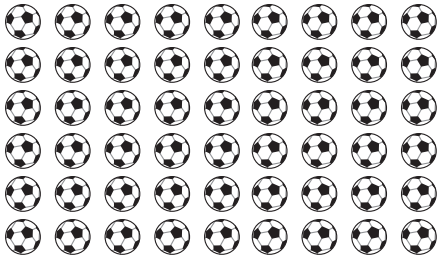

6 x ☐ = ☐

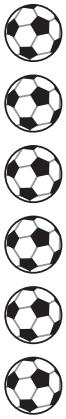

6 x ☐ = ☐

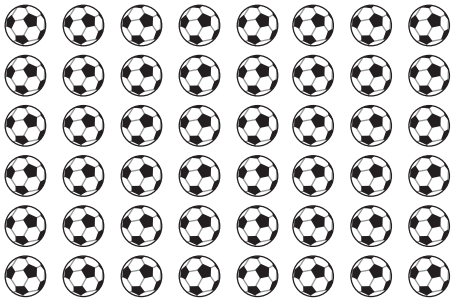

6 x ☐ = ☐

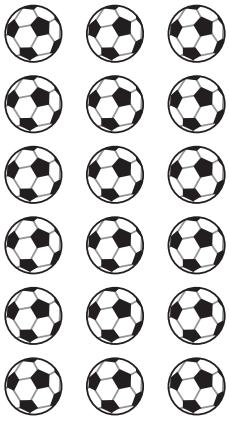

6 x ☐ = ☐