Name: _____

Compare Fractions

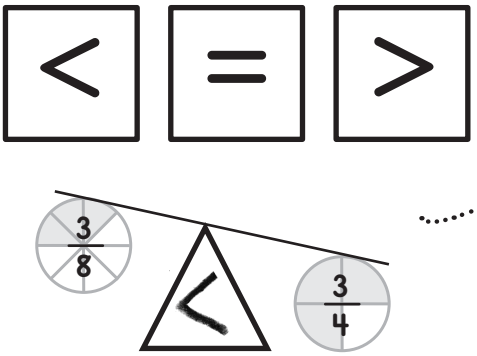

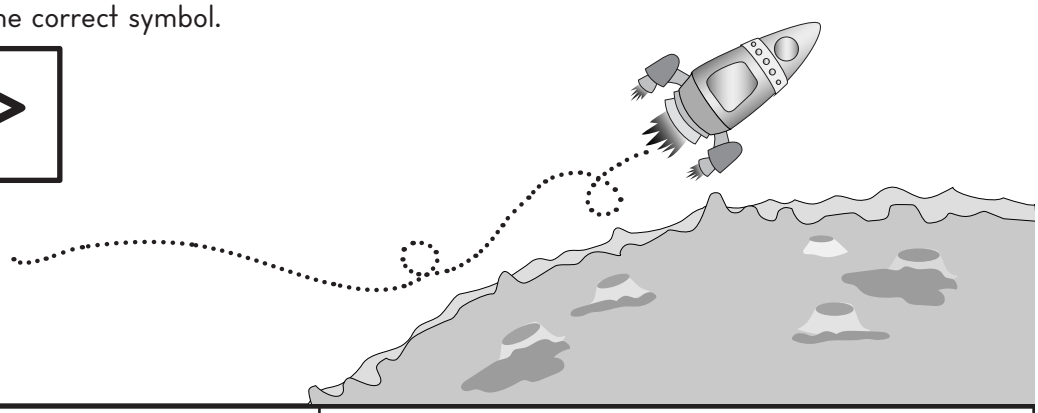

Compare each pair, and write the correct symbol.

Same Denominator

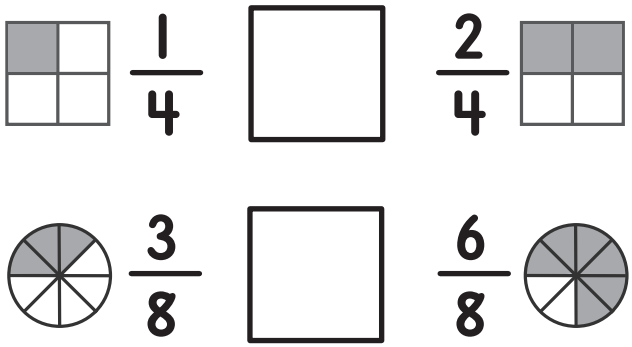

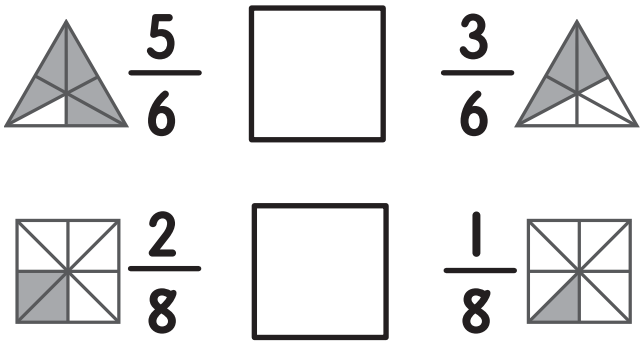

Equivalent Fraction

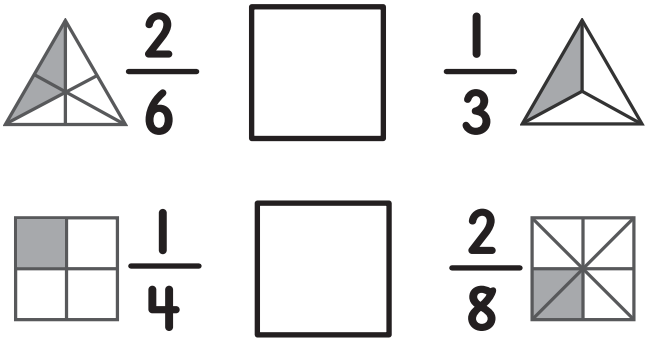

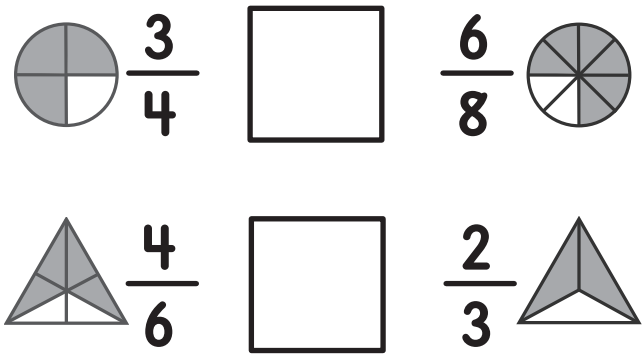

Same Numerator

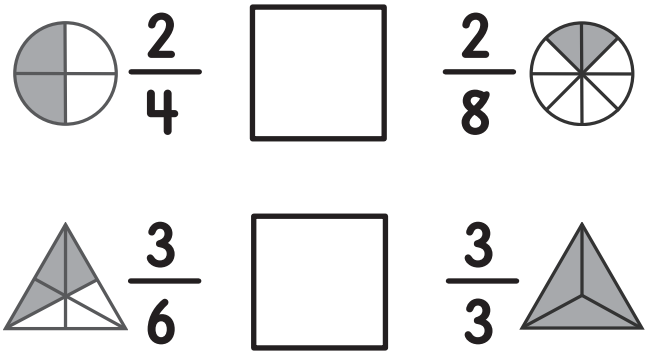

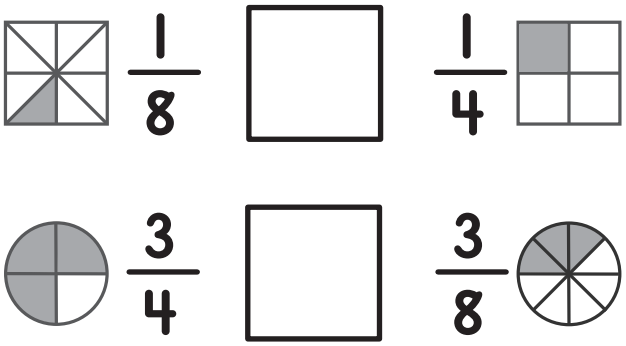