Name: _____

# Robot Fractions

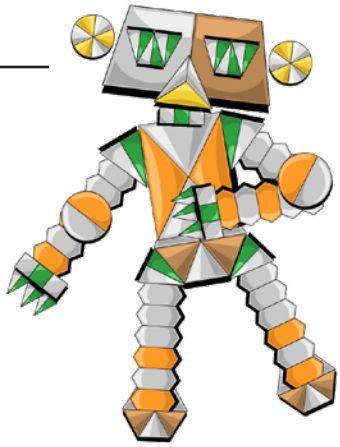

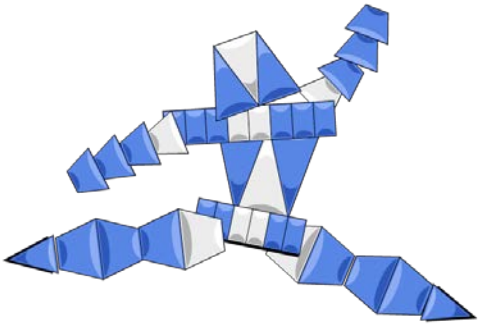

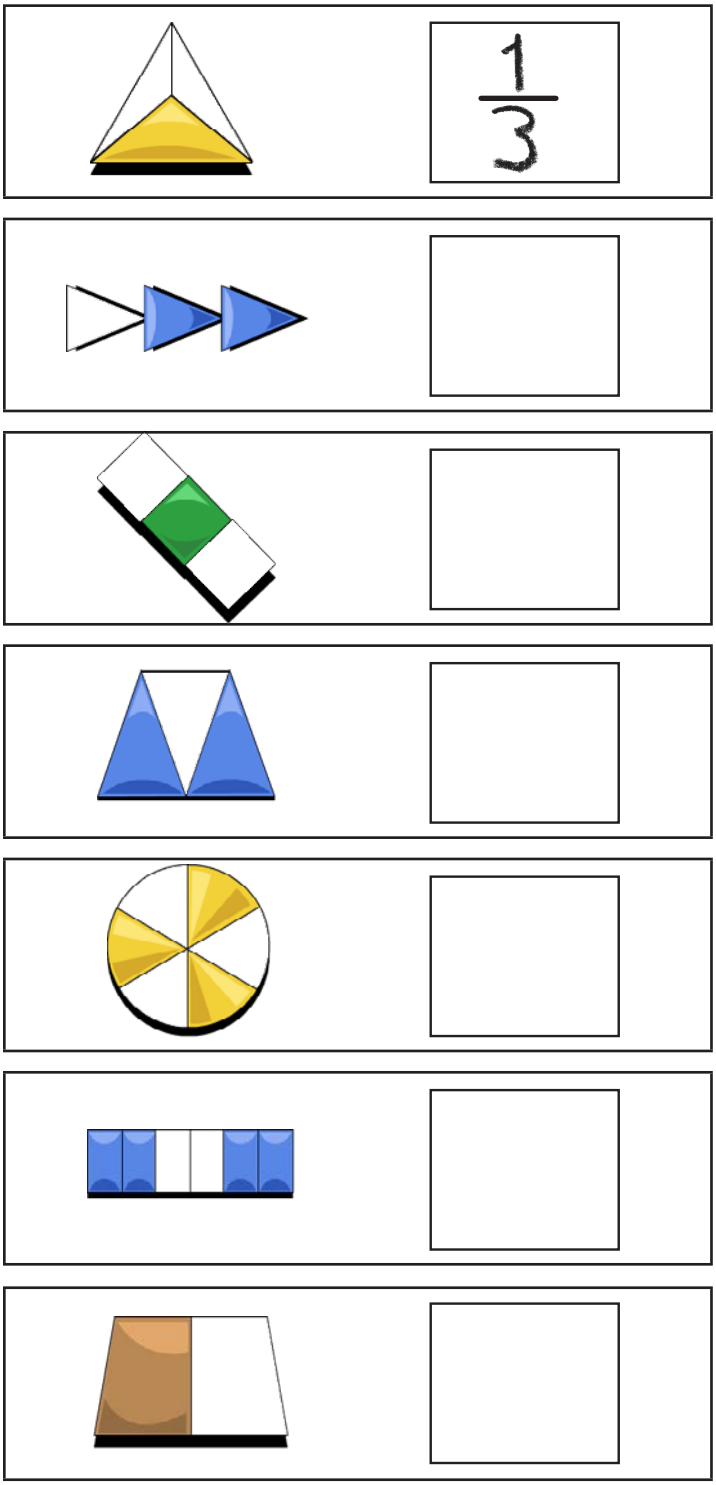

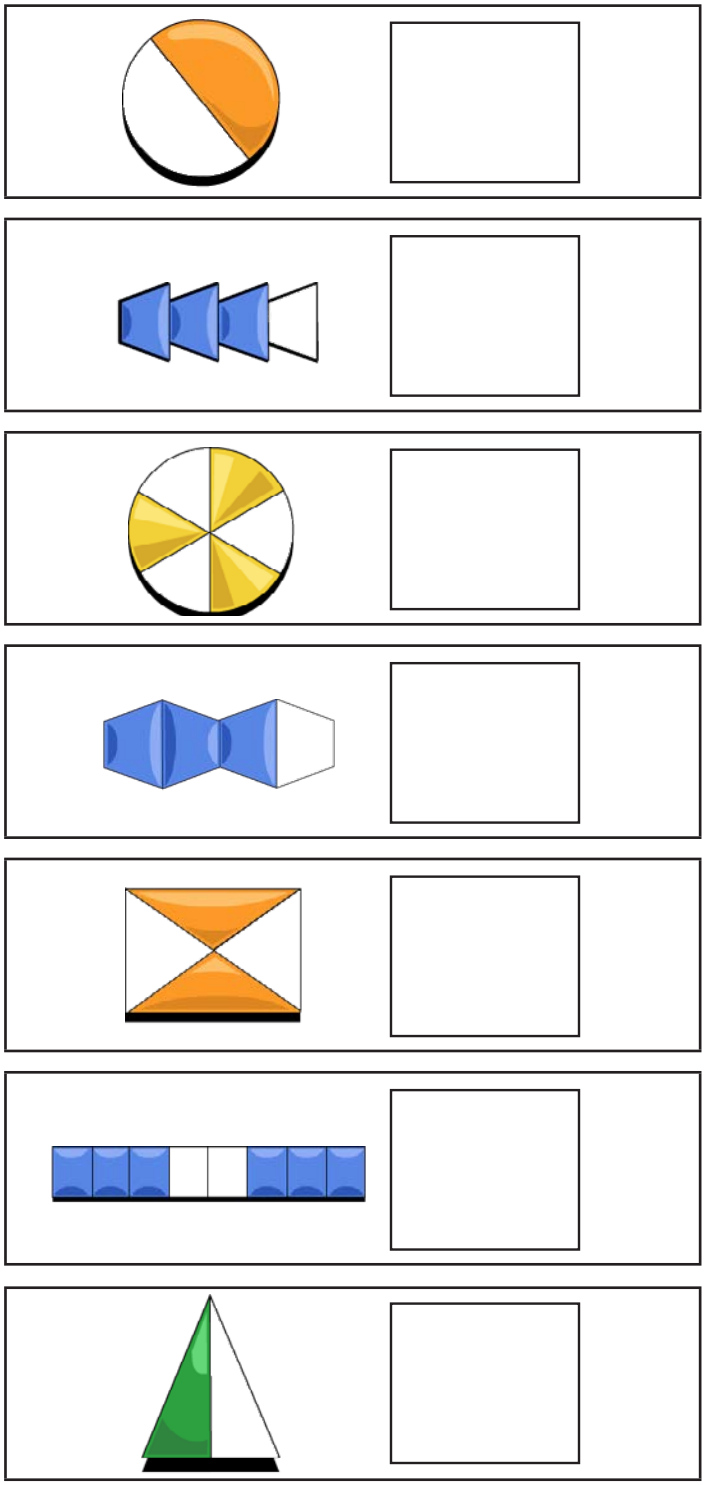

Write the fraction for the colored part of each shape.

Is it $\frac{1}{2}$, $\frac{1}{3}$, $\frac{2}{3}$ or $\frac{3}{4}$ ?

COMMON CORE | 3.G.A.2

Starfall®
teach.starfall.com